Counting Objects Less than 10 Name: _____

Count the number of creatures in each box. Write the answer in the space provided.

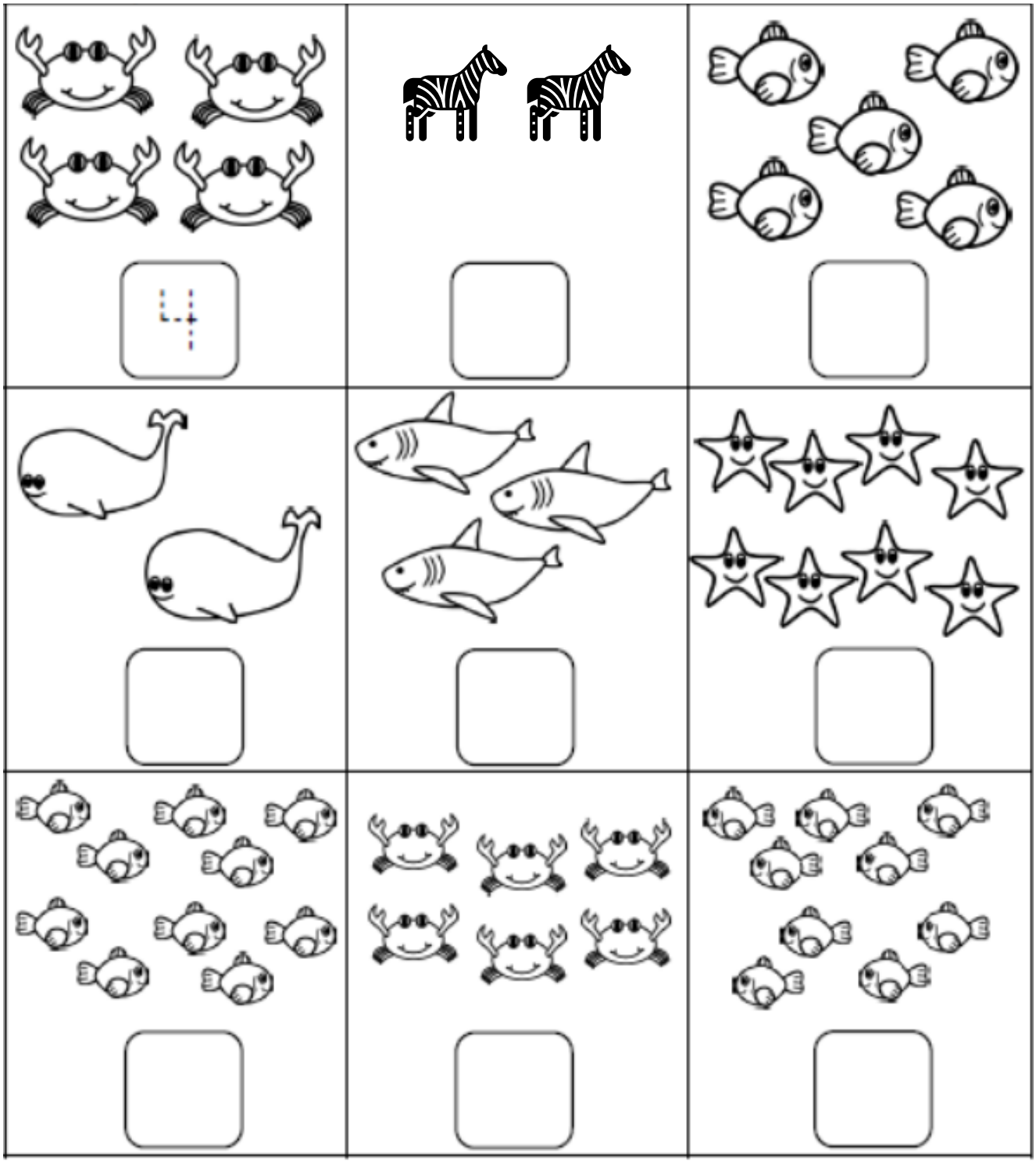